Boşluklara 8 rakamını çizelim

8

8

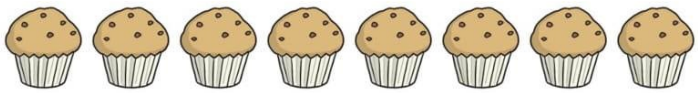

kaç tane kek var?

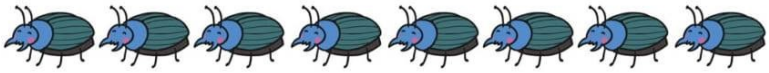

kaç tane böcek var?

kaç tane altın para var?

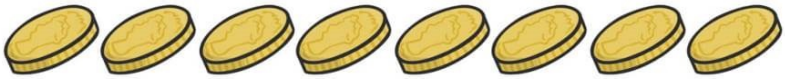

Ok yönünde ilerleyip sayıyı önce parmağınla sonra çizerek tamamla...

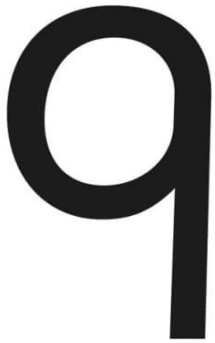

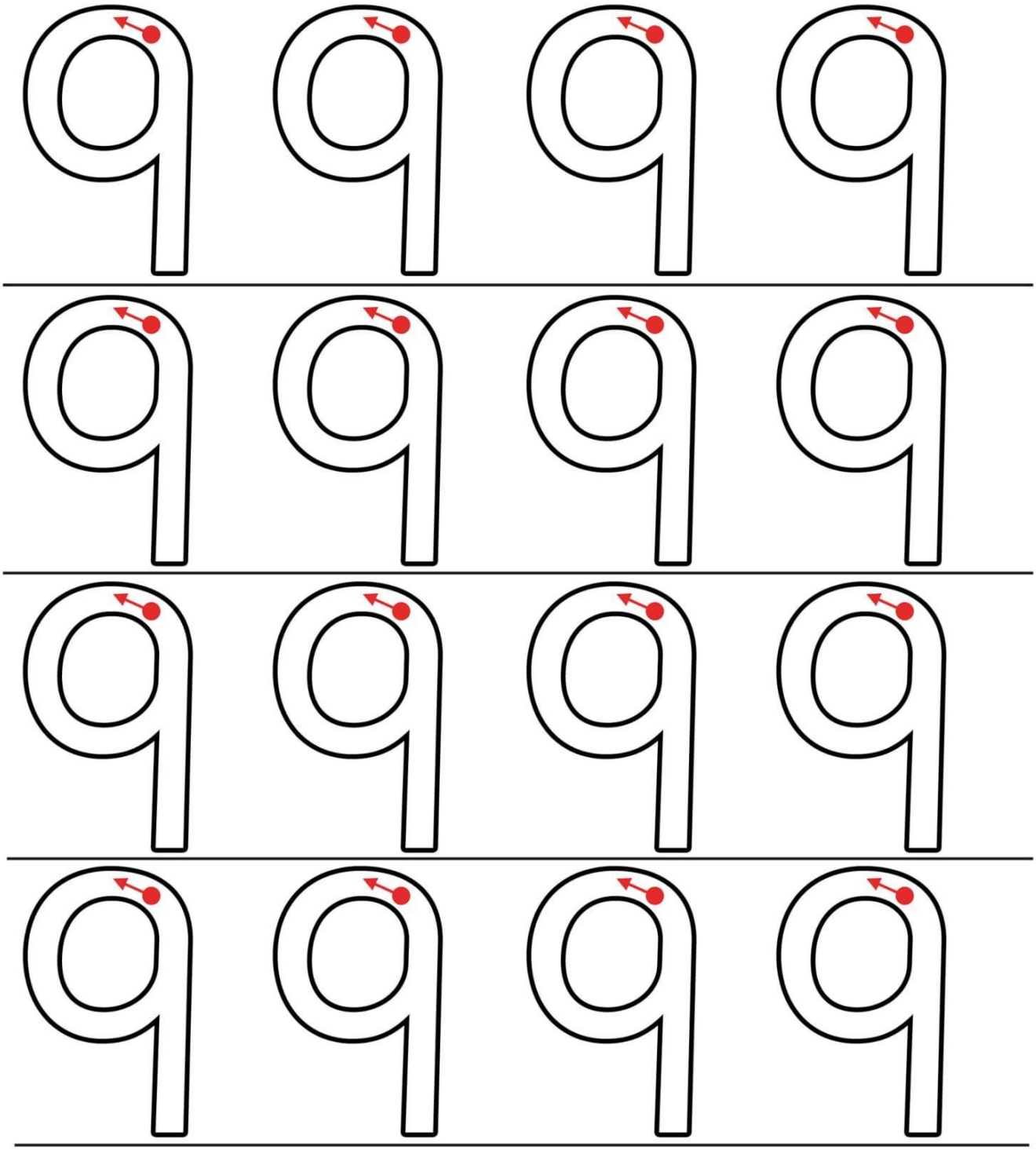

Ok yönünde ilerleyip
sayıyı önce parmağınla
sonra çizerek tamamla...

9

9 9 9 9

9 9 9 9

9 9 9 9

9 9 9 9

Boşluklara 9 rakamını çizelim

9

9

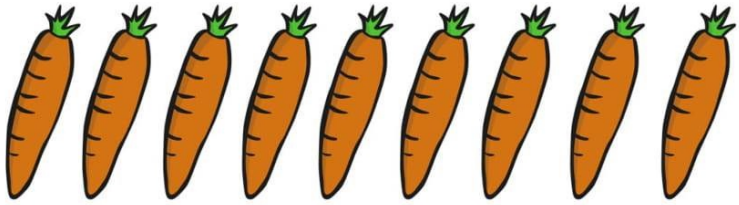

kaç tane havuç var?

kaç tane limon var?

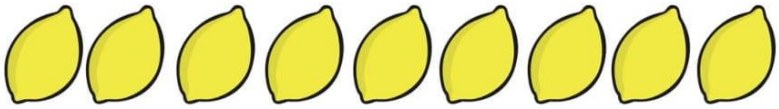

kaç tane kurbağa var

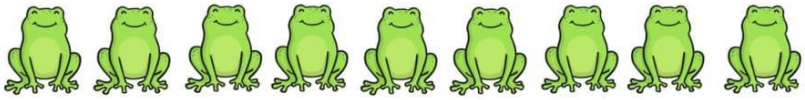

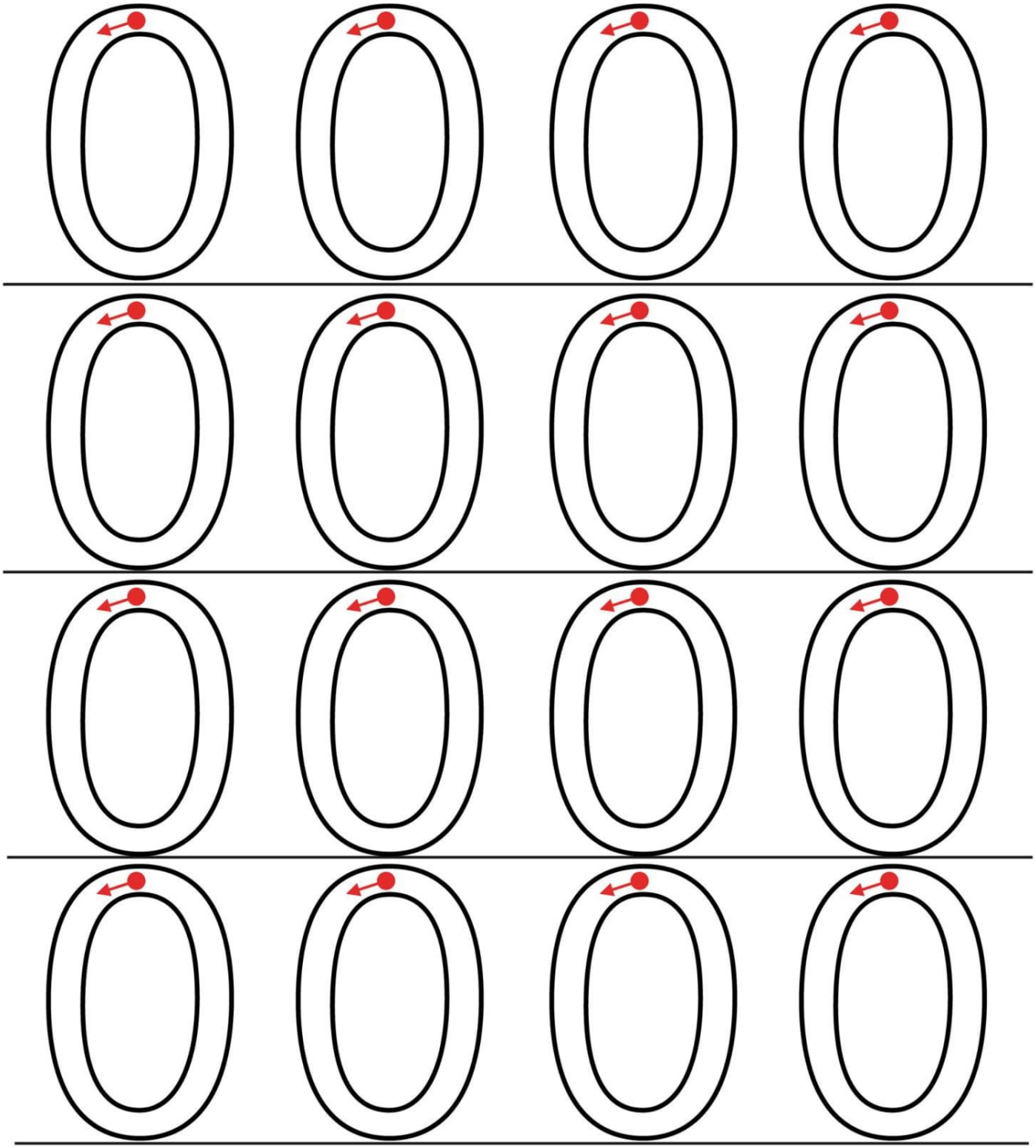

Ok yönünde ilerleyip
sayıyı önce parmağınla,
sonra çizerek tamamla...

Ok yönünde ilerleyip sayıyı önce parmağınla sonra çizerek tamamla...

0

0 0 0 0

0 0 0 0

0 0 0 0

0 0 0 0

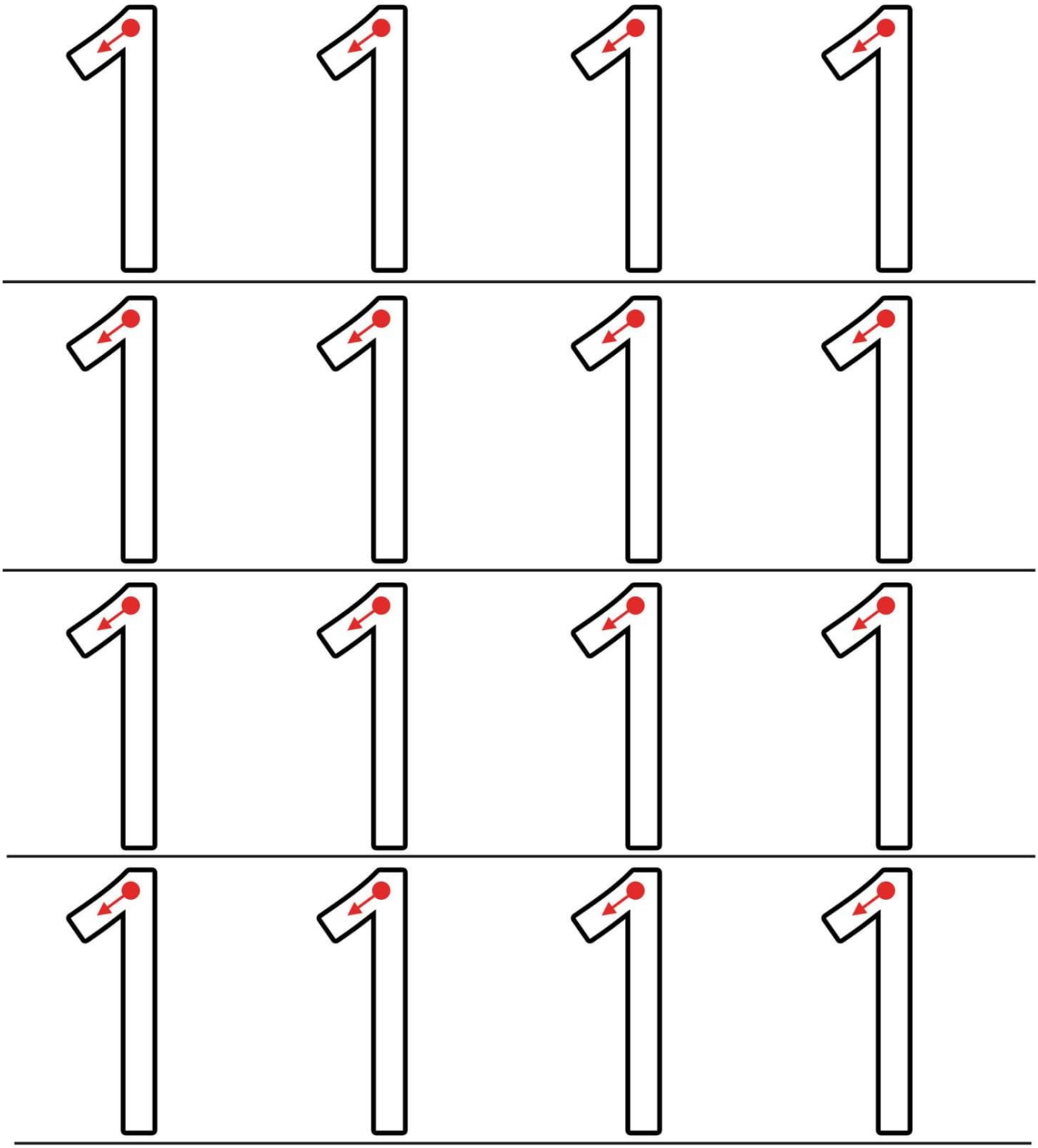

Ok yönünde ilerleyip
sayıyı önce parmağınla
sonra çizerek tamamla...

1

Ok yönünde ilerleyip sayıyı
önce parmağınla sonra
çizerek tamamla...

1

1 1 1 1

1 1 1 1

1 1 1 1

1 1 1 1

Boşluklara 1 rakamını yazalım

1

1

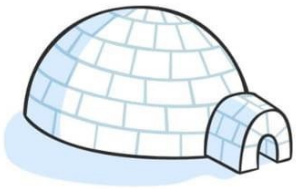

Kaç tane iglo var?

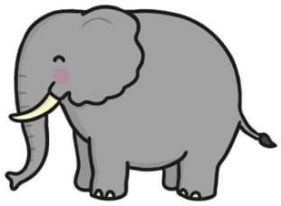

Kaç tane fil var?

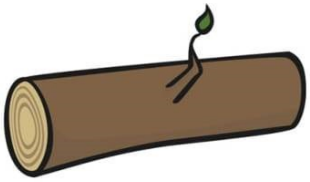

Kaç tane kütük var?

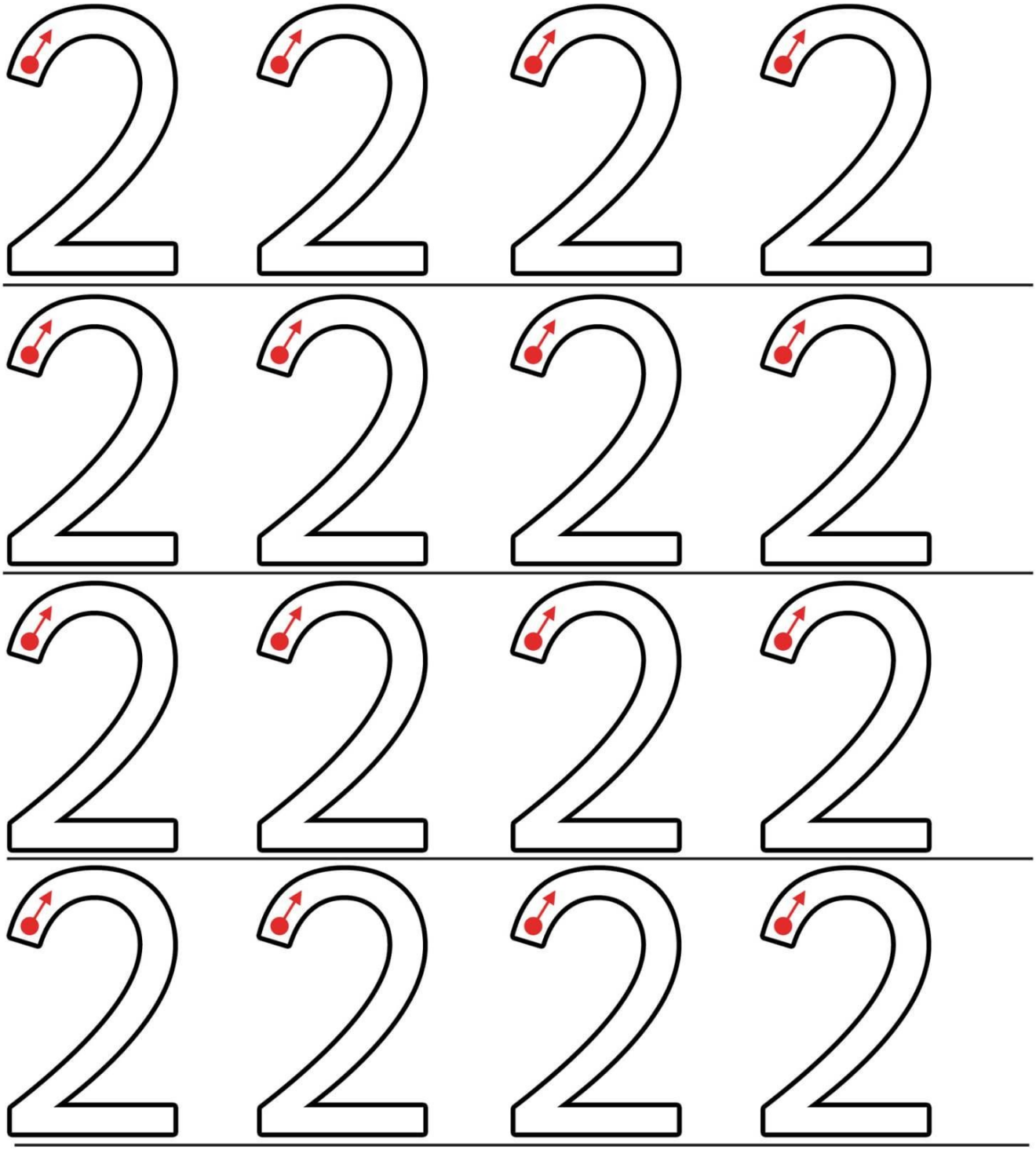

Ok yönünde ilerleyip sayıyı önce parmağınla sonra çizerek tamamla...

2

Ok yönünde ilerleyip sayıyı
önce parmağınla sonra
çizerek tamamla...

2

2 2 2 2

2 2 2 2

2 2 2 2

2 2 2 2

Boşluklara 2 rakamını yazalım

2

2

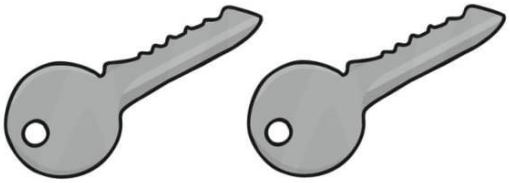

Kaç tane anahtar var ?

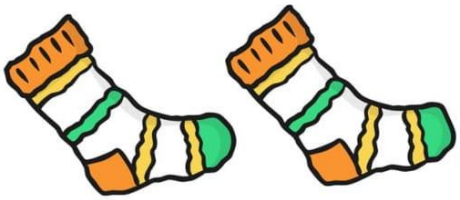

Kaç tane çorap var?

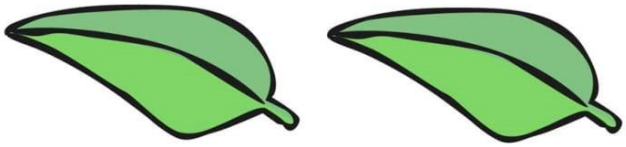

Kaç tane yaprak var?

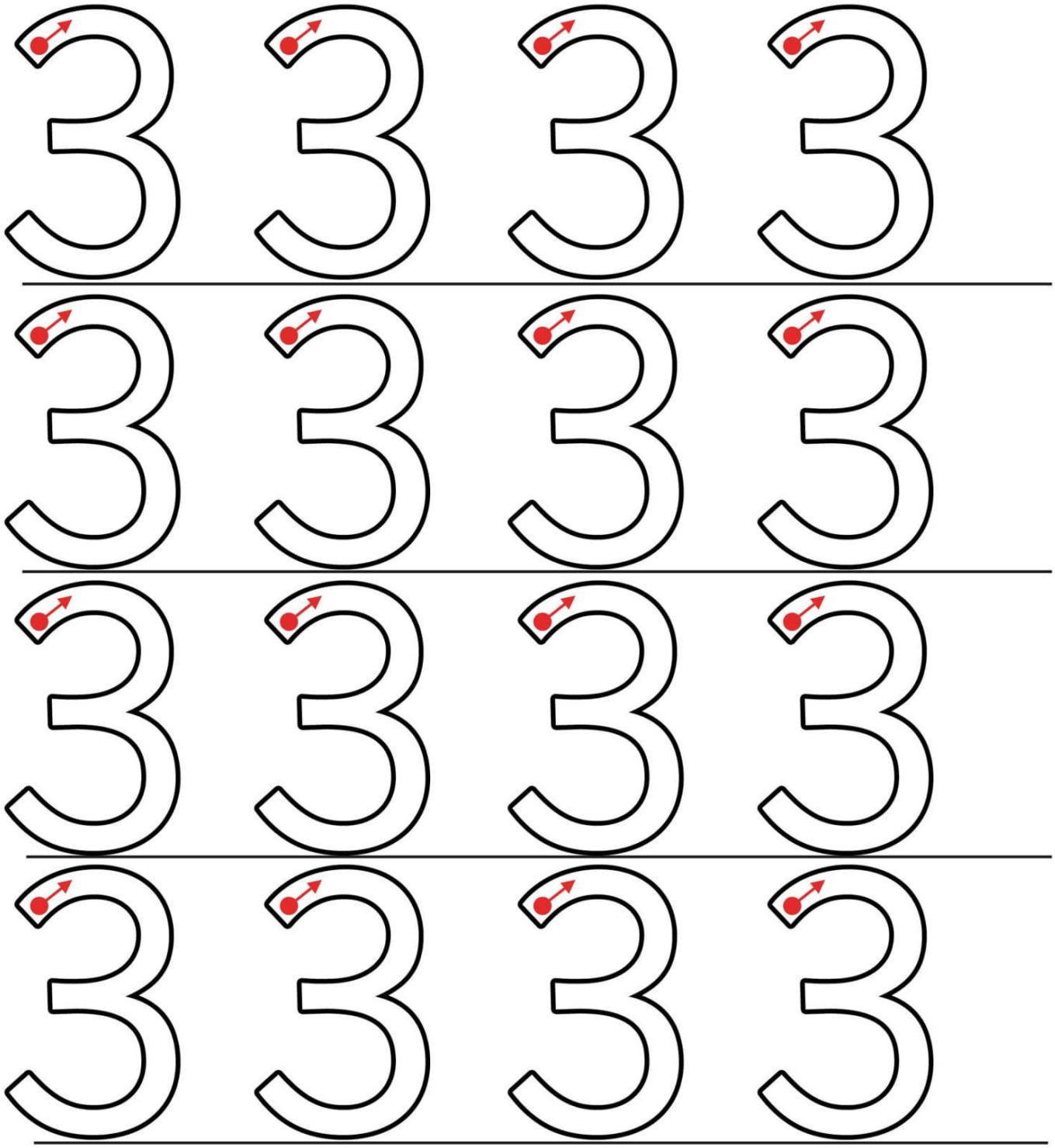

Ok yönünde ilerleyip sayıyı önce parmağınla sonra çizerek tamamla...

3

Önce parmağınla sonra kaleminle 3 rakamının üstünden geç ve tamamla

3

3 3 3 3

3 3 3 3

3 3 3 3

3 3 3 3

Boşluklara 3 rakamını çizelim...

3

3

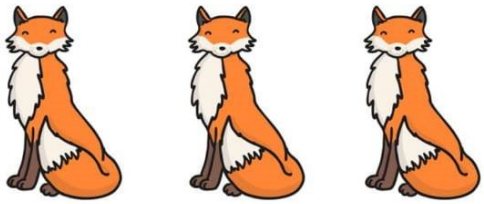

kaç tane tilki var?

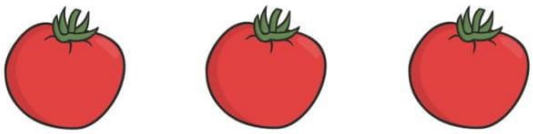

kaç tane domates var?

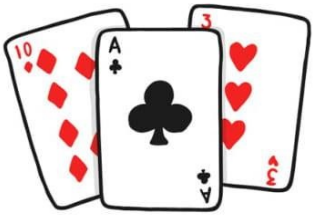

kaç tane kart var ?

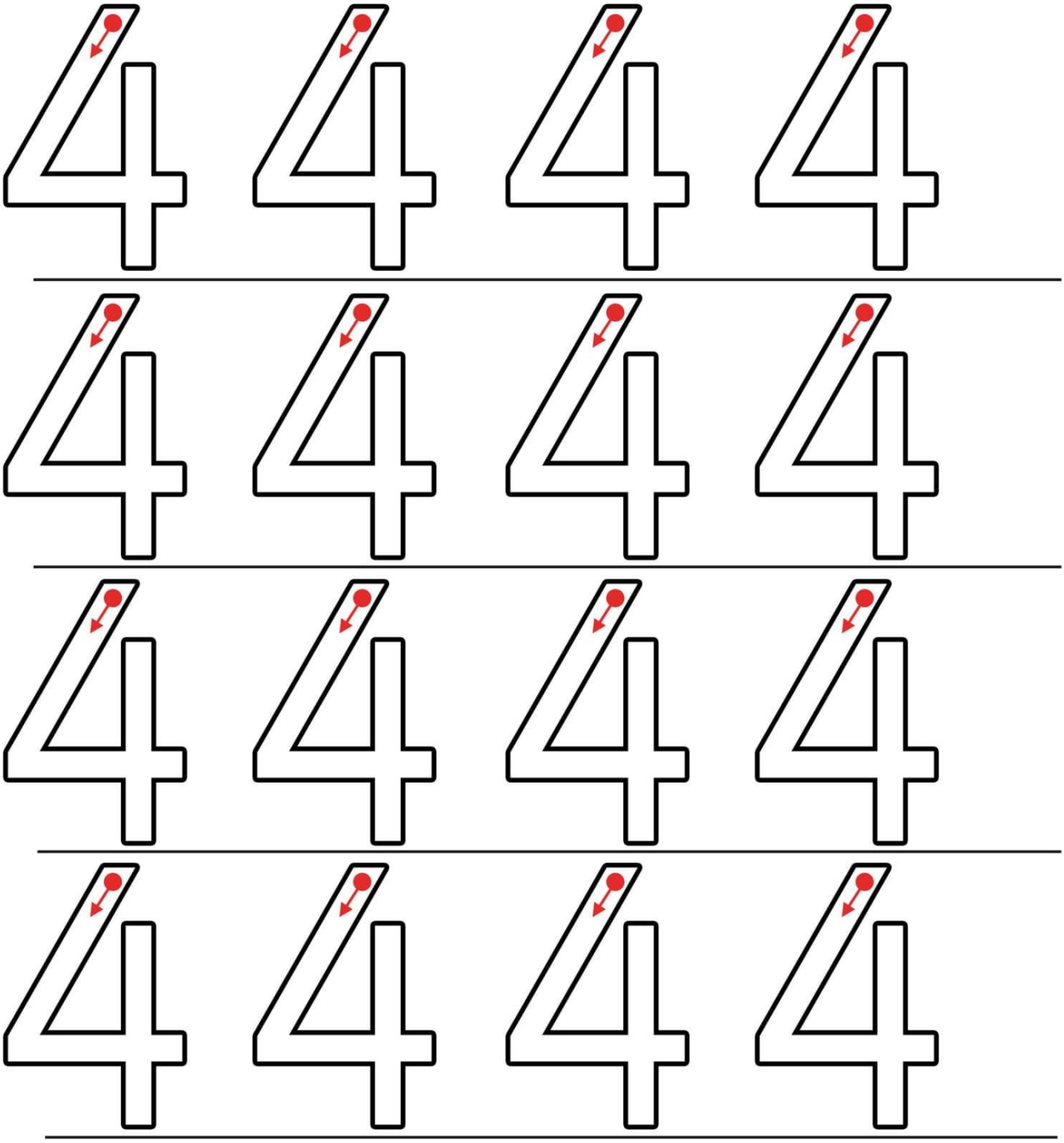

Ok yönünde ilerleyip
sayıyı önce parmağınla
sonra çizerek tamamla...

4

Ok yönünde ilerleyip sayıyı önce parmağınla sonra çizerek tamamla...

4

4 4 4 4

4 4 4 4

4 4 4 4

4 4 4 4

Boşluklara 4 rakamını çizelim...

4

4

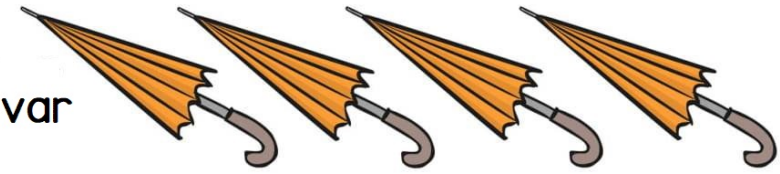

kaç tane şemsiye var

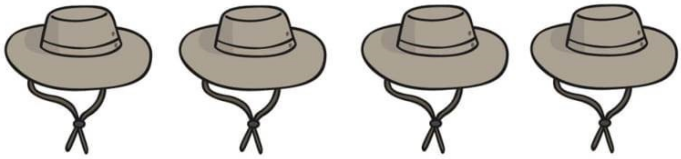

kaç tane şapka var?

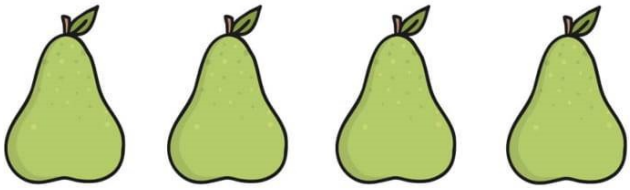

kaç tane armut var?

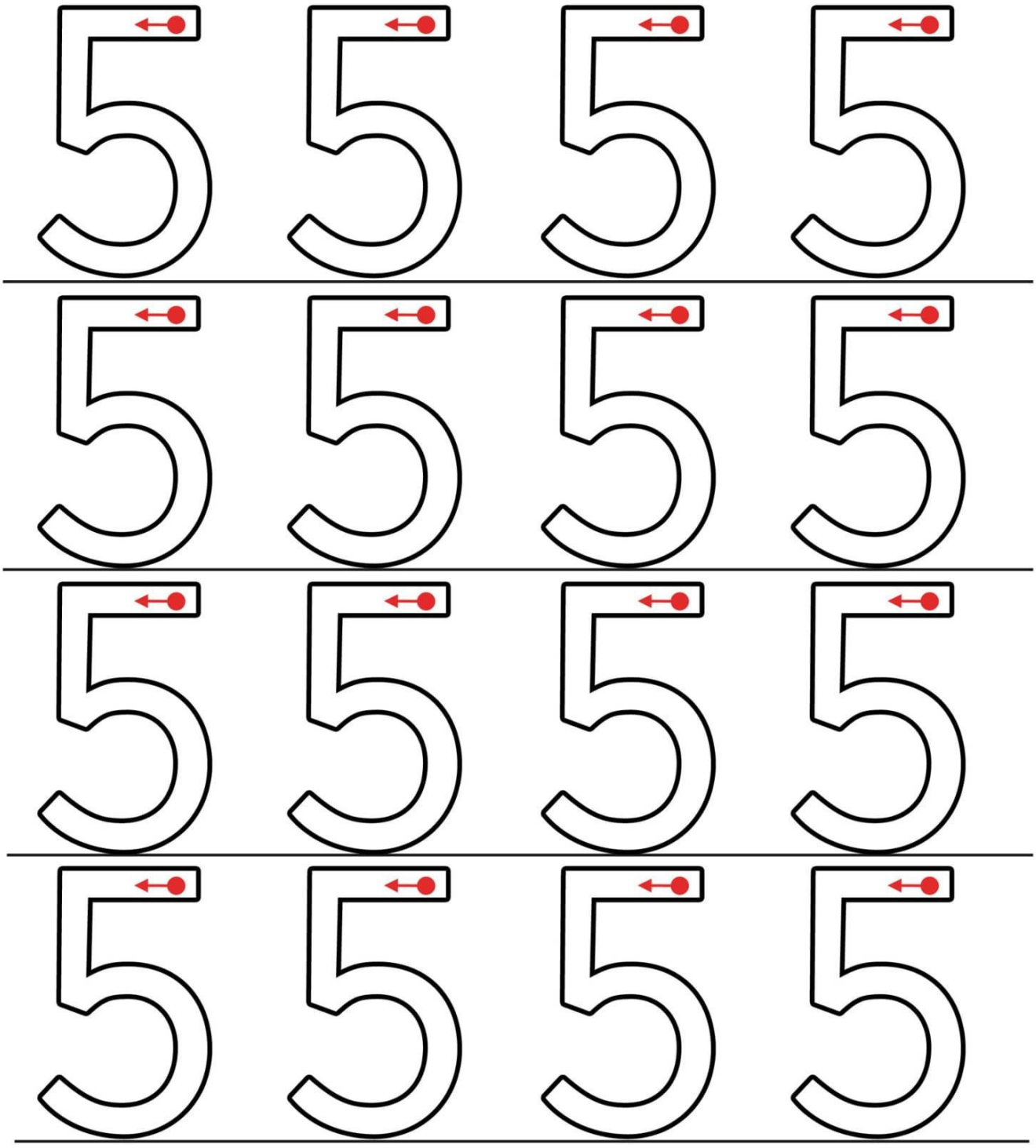

Ok yönünde ilerleyip sayıyı önce parmağınla sonra çizerek tamamla...

5

Ok yönünde ilerleyip sayıyı önce parmağınla sonra çizerek tamamla...

5

5 5 5 5

5 5 5 5

5 5 5 5

5 5 5 5

Boşluklara 5 rakamını çizelim

5

5

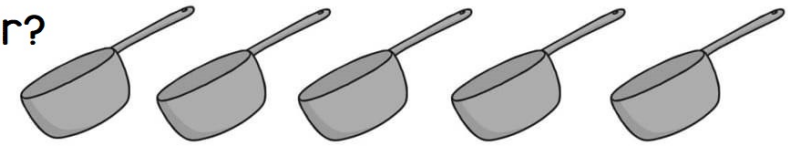

kaç tane tava var?

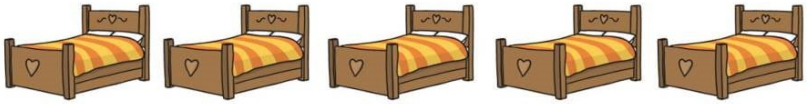

kaç tane yatak var ?

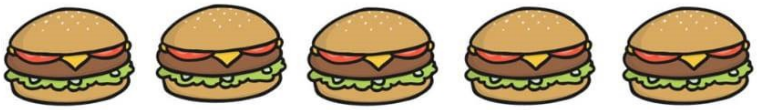

kaç tane hamburger var?

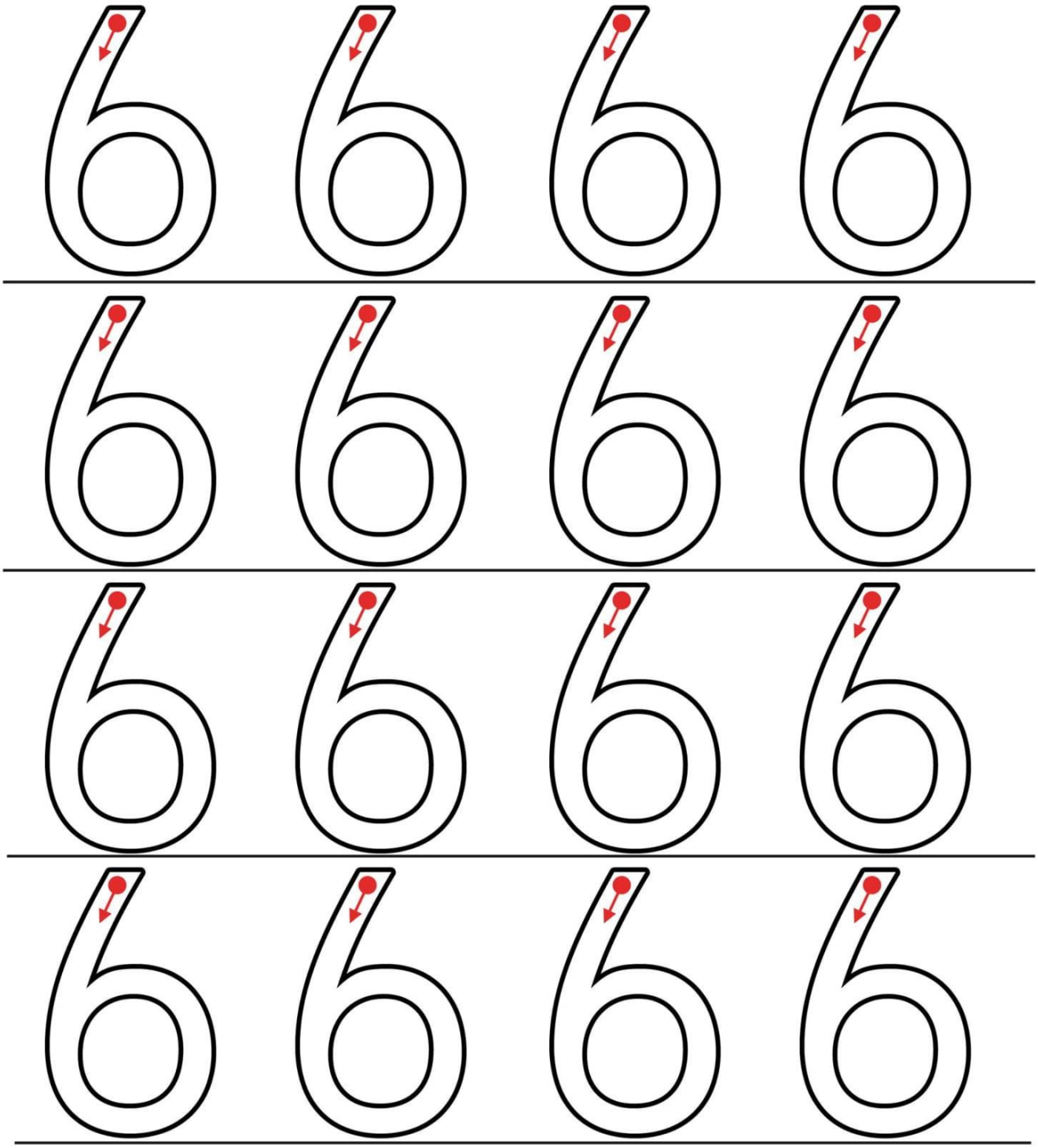

Ok yönünde ilerleyip sayıyı
önce parmağınla sonra
çizerek tamamla...

6

Ok yönünde ilerleyip sayıyı önce parmağınla sonra çizerek tamamla...

6

6 6 6 6

6 6 6 6

6 6 6 6

6 6 6 6

Boşluklara 6 rakamını çizelim...

6

6

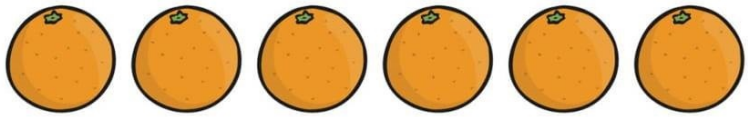

kaç tane portakal var?

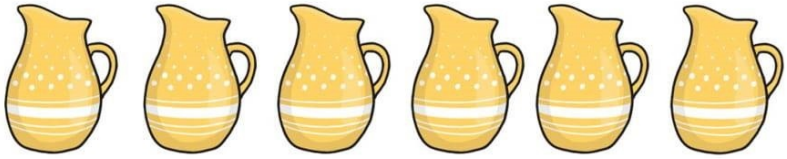

kaç tane sürahi var?

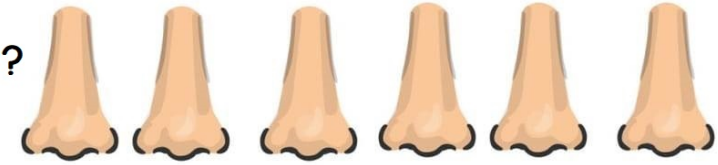

kaç tane burun var?

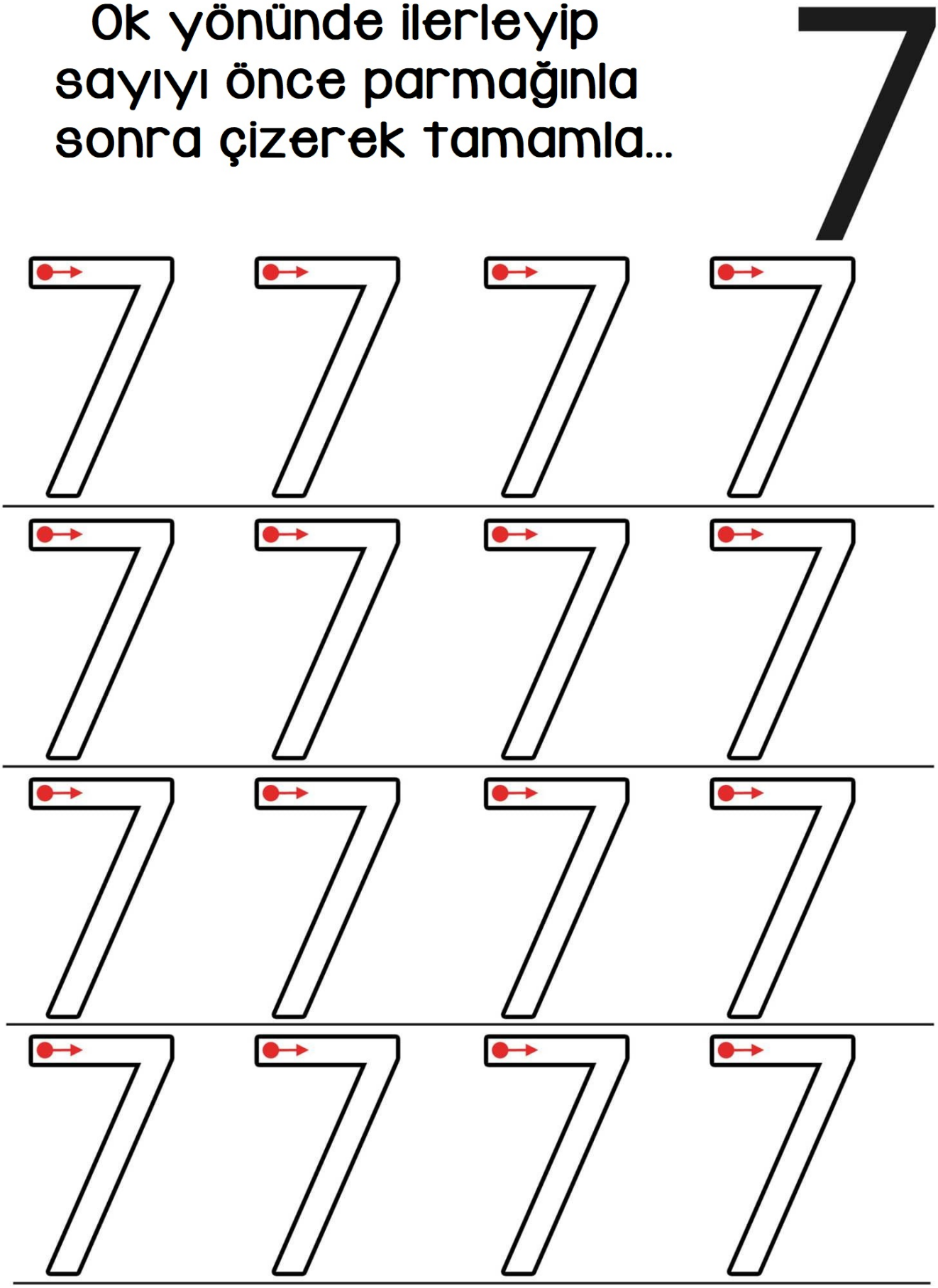

Ok yönünde ilerleyip
sayıyı önce parmağınla
sonra çizerek tamamla...

Ok yönünde ilerleyip
sayıyı önce parmağınla
sonra çizerek tamamla...

7

7 7 7 7

7 7 7 7

7 7 7 7

7 7 7 7

Boşluklara 7 rakamını çizelim

7

7

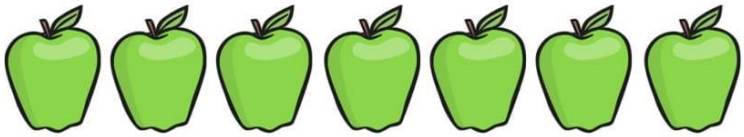

kaç tane elma var?

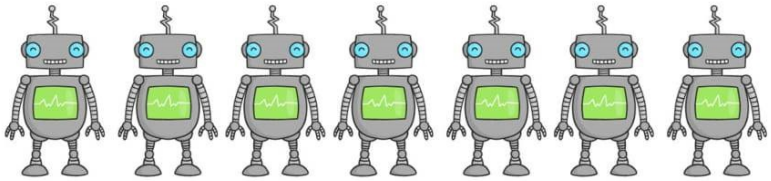

kaç tane robot var?

kaç tane bulut var?

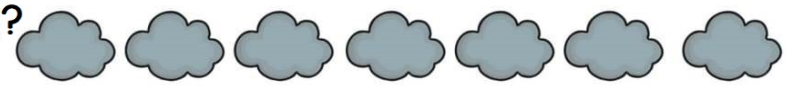

Ok yönünde ilerleyip sayıyı önce parmağınla sonra çizerek tamamla...

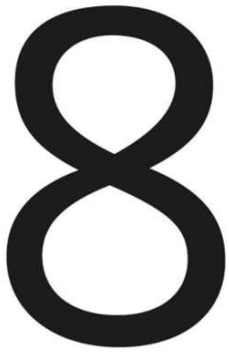

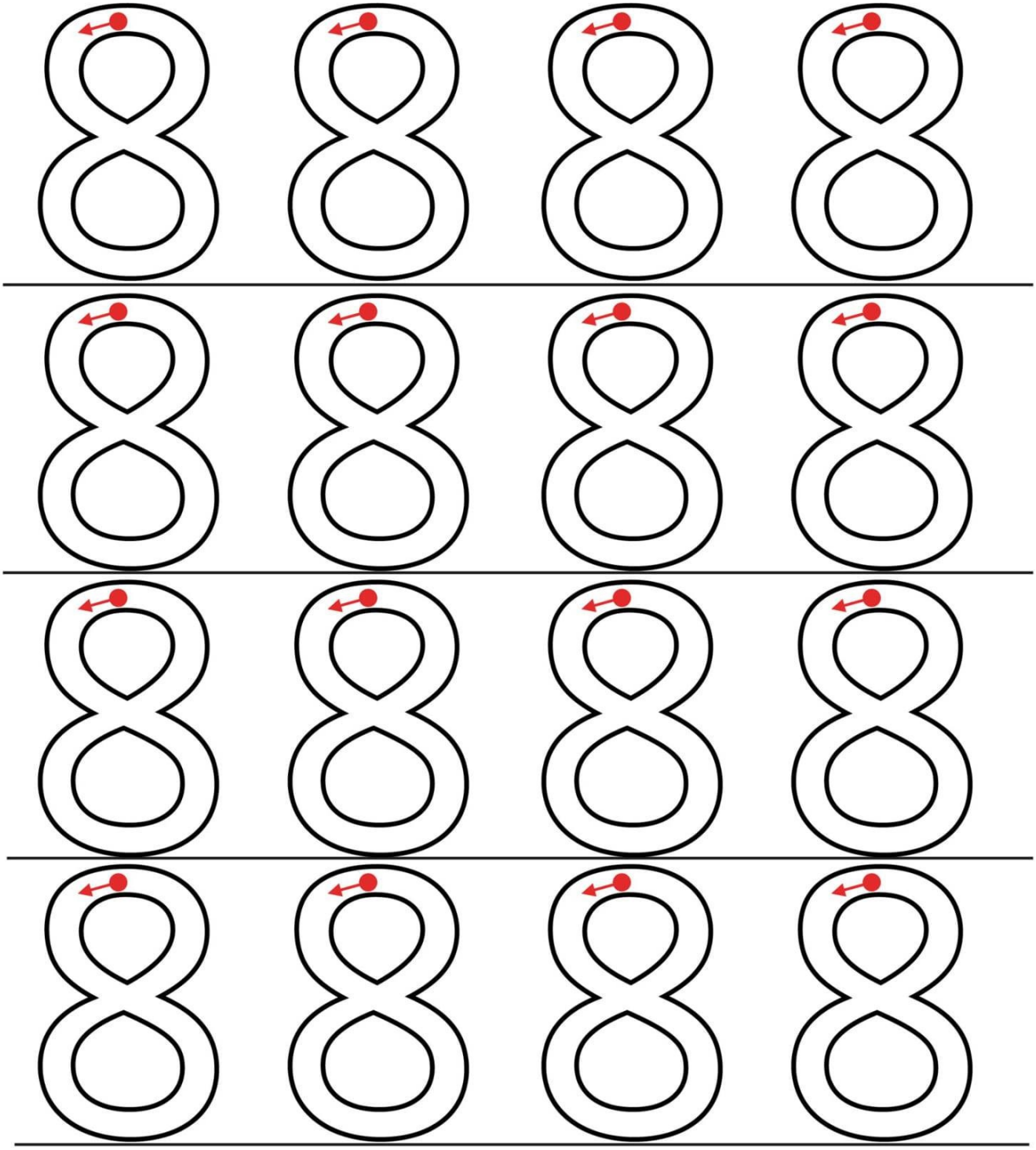

Ok yönünde ilerleyip sayıyı önce parmağınla sonra çizerek tamamla...

8

8 8 8 8

8 8 8 8

8 8 8 8

8 8 8 8